Name: _____ Primary 5-a-day Gold

6th June

Simplify $\frac{16}{28}$

8^3

Change 0.43 kilograms to grams

Emily buys a car for £9,000

She pays a 25% deposit for the car.

She then pays the rest of the cost in 10 equal payments.

How much was each payment?

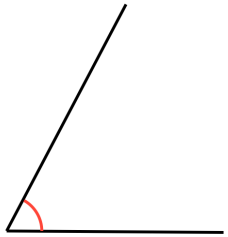

Measure the size of this angle

© Corbettmaths 2017

Name: _____ Primary 5-a-day Gold

6th June

Simplify $\frac{16}{28}$

8^3

Change 0.43 kilograms to grams

Emily buys a car for £9,000

She pays a 25% deposit for the car.

She then pays the rest of the cost in 10 equal payments.

How much was each payment?

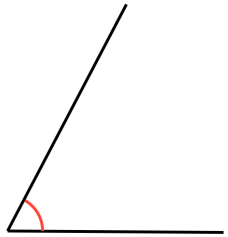

Measure the size of this angle

© Corbettmaths 2017