Name: _____ Primary 5-a-day Gold

30th May

10^3

$7.529 + 9.68$

Write down all the common factors of 12 and 30

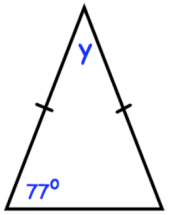

Work out the size of angle y

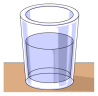

There are 22 pupils in a class.

The teacher has 10 litres of water.

She pours 240 millilitres of water for every pupil.

How much water is left over?

© Corbettmaths 2017

Name: _____ Primary 5-a-day Gold

30th May

10^3

$7.529 + 9.68$

Write down all the common factors of 12 and 30

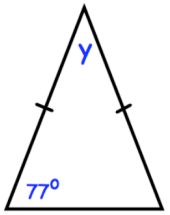

Work out the size of angle y

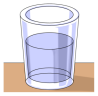

There are 22 pupils in a class.

The teacher has 10 litres of water.

She pours 240 millilitres of water for every pupil.

How much water is left over?

© Corbettmaths 2017

www.corbettmaths.com