Name: _____ Primary 5-a-day Bronze

25th March

5×0

8×8

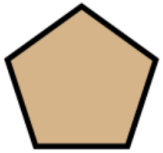

Name this shape

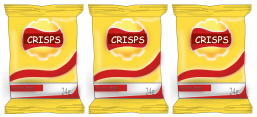

Henry has **£3**

He buys **3** packets of crisps costing **60p each**

How much money does he have left?

Fill in the missing numbers

$$\begin{array}{r} 3\,\square \\ +\ \square\,8 \\ \hline 8\,2 \end{array}$$

© Corbettmaths 2017

Name: _____ Primary 5-a-day Bronze

25th March

5×0

8×8

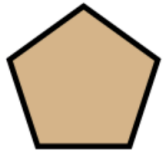

Name this shape

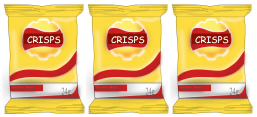

Henry has **£3**

He buys **3** packets of crisps costing **60p each**

How much money does he have left?

Fill in the missing numbers

$$\begin{array}{r} 3\,\square \\ +\ \square\,8 \\ \hline 8\,2 \end{array}$$

© Corbettmaths 2017

www.corbettmaths.com