Name: _____ Primary 5-a-day Gold

15th March

50% of 380

45×31

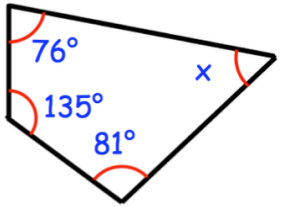

Find the size of angle x

The cost of a plumber is found by

£15 x number of hours

Mr Smith hires a plumber and the job lasts 13 hours.

Work out the total cost.

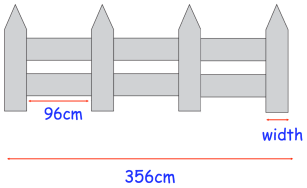

A fence has four posts, equally spaced. Each space between the posts is 96cm Work out the width of each post.

© Corbettmaths 2017

Name: _____ Primary 5-a-day Gold

15th March

50% of 380

45×31

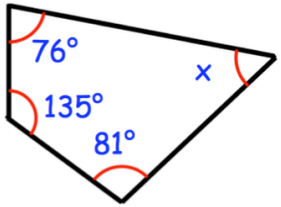

Find the size of angle x

The cost of a plumber is found by

£15 x number of hours

Mr Smith hires a plumber and the job lasts 13 hours.

Work out the total cost.

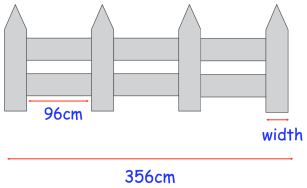

A fence has four posts, equally spaced. Each space between the posts is 96cm Work out the width of each post.

© Corbettmaths 2017