Name: _____ Primary 5-a-day Gold

17th March

48×40

$1{,}675 \div 100$

Jo has 80 sweets.

She gives 75% of the sweets to her friends.

How many sweets does Jo have left?

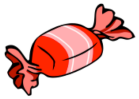

Work out the size of the angle y.

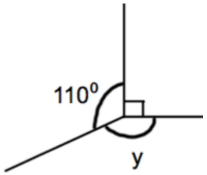

Write the number 125 in Roman numerals

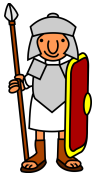

© Corbettmaths 2017

Name: _____ Primary 5-a-day Gold

17th March

48×40

$1{,}675 \div 100$

Jo has 80 sweets.

She gives 75% of the sweets to her friends.

How many sweets does Jo have left?

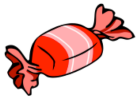

Work out the size of the angle y.

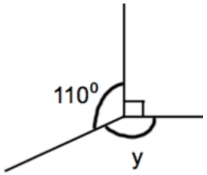

Write the number 125 in Roman numerals

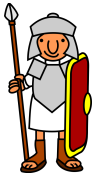

© Corbettmaths 2017