Name: _____ Primary 5-a-day Gold

30th March

$5.8 + 2.305 + 1.096$

$\frac{7}{10} - \frac{1}{5}$

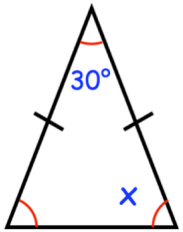

Find x

A bucket weighs 900g

When half filled with water the bucket weighs 2.5kg

Work out how a bucket filled with water will weigh.

James says that $\frac{2}{3} = 66\%$

Explain why James is incorrect.

Name: _____ Primary 5-a-day Gold

30th March

$5.8 + 2.305 + 1.096$

$\frac{7}{10} - \frac{1}{5}$

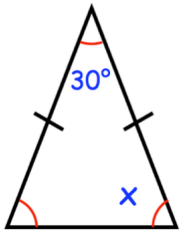

Find x

A bucket weighs 900g

When half filled with water the bucket weighs 2.5kg

Work out how a bucket filled with water will weigh.

James says that $\frac{2}{3} = 66\%$

Explain why James is incorrect.

© Corbettmaths 2017 www.corbettmaths.com