Name: _____ Primary 5-a-day Platinum

16th July

$\frac{5}{6}$ of 19,068

65% of 2,000

Draw a 205° angle

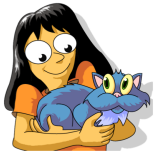

Georgie is 13 years old today.

How many days old is she?

m is a whole number.

7*m* is greater than 50
10*m* is less than 115

Write all the numbers that *m* could be

© Corbettmaths 2017

Name: _____ Primary 5-a-day Platinum

16th July

$\frac{5}{6}$ of 19,068

65% of 2,000

Draw a 205° angle

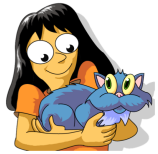

Georgie is 13 years old today.

How many days old is she?

m is a whole number.

7*m* is greater than 50
10*m* is less than 115

Write all the numbers that *m* could be

© Corbettmaths 2017

www.corbettmaths.com