Name: _____ Primary 5-a-day Silver

26th April

$$\frac{5}{9} - \frac{2}{9}$$

$$5 \times 8 \times 9 \times 2$$

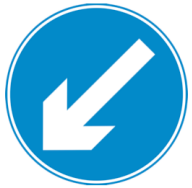

Draw the line of symmetry on the road sign

Jamie has £98
Anne has £16 more than Jamie
Tom has twice as much money as Anne

How much money do they all have in total?

Circle the number that is **10 times** greater than one hundred and forty.

1,040 14 1,004 1,400 140

© Corbettmaths 2017

Name: _____ Primary 5-a-day Silver

26th April

$$\frac{5}{9} - \frac{2}{9}$$

$$5 \times 8 \times 9 \times 2$$

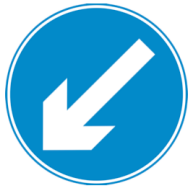

Draw the line of symmetry on the road sign

Jamie has £98
Anne has £16 more than Jamie
Tom has twice as much money as Anne

How much money do they all have in total?

Circle the number that is **10 times** greater than one hundred and forty.

1,040 14 1,004 1,400 140

© Corbettmaths 2017

www.corbettmaths.com