Name: _____ Primary 5-a-day Silver

11th August

9×33

$650 - 175$

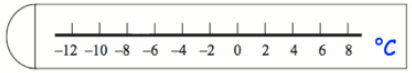

Show the temperature –7°C on the thermometer with an arrow

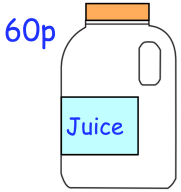

At a concert, each drink costs 60p.

Noah buys 6 drinks and pays with a £5 note.

How much change does he get?

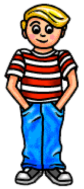

Jack is 1.6 metres tall

Write this height in centimetres

© Corbettmaths 2017

Name: _____ Primary 5-a-day Silver

11th August

9×33

$650 - 175$

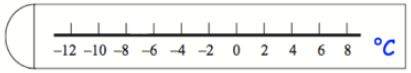

Show the temperature –7°C on the thermometer with an arrow

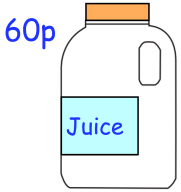

At a concert, each drink costs 60p.

Noah buys 6 drinks and pays with a £5 note.

How much change does he get?

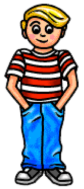

Jack is 1.6 metres tall

Write this height in centimetres

© Corbettmaths 2017 www.corbettmaths.com