Name: _____ Primary 5-a-day Silver

27th December

$2 - 7$	$\frac{3}{4}$ of 240
Round 39.81 to the nearest whole number	Write the **digit** that is in the tens place
A right angle is shown Find the size of the angle x	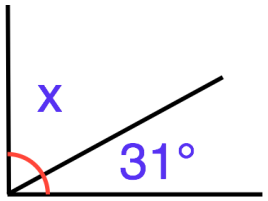
Miss Jackson has 200 sweets. She gives 4 sweets each to 10 children and she gives 3 sweets each to 15 children. How many sweets does Miss Jackson have left?	

© Corbettmaths 2017

Name: _____ Primary 5-a-day Silver

27th December

$2 - 7$	$\frac{3}{4}$ of 240
Round 39.81 to the nearest whole number	Write the **digit** that is in the tens place
A right angle is shown Find the size of the angle x	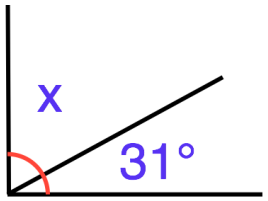
Miss Jackson has 200 sweets. She gives 4 sweets each to 10 children and she gives 3 sweets each to 15 children. How many sweets does Miss Jackson have left?	

© Corbettmaths 2017 www.corbettmaths.com