Name: _____ Primary 5-a-day Silver

17th July

$80{,}000 - 7{,}000$	$4{,}000 \div 10$
What type of angle is shown?	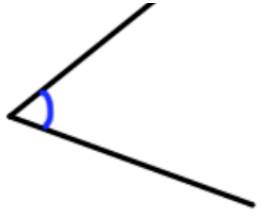
A song lasts 4 minutes 18 seconds. How long does the song last in seconds?	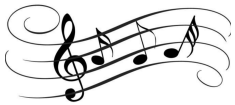
Draw all the lines of symmetry on the square.	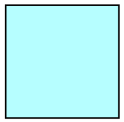

© Corbettmaths 2017

Name: _____ Primary 5-a-day Silver

17th July

$80{,}000 - 7{,}000$	$4{,}000 \div 10$
What type of angle is shown?	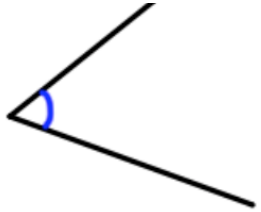
A song lasts 4 minutes 18 seconds. How long does the song last in seconds?	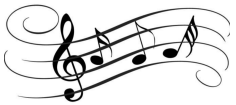
Draw all the lines of symmetry on the square.	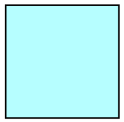

© Corbettmaths 2017 www.corbettmaths.com