Name: _____ Primary 5-a-day Silver

23rd July

$1{,}670 - 901$

$96 \div 12$

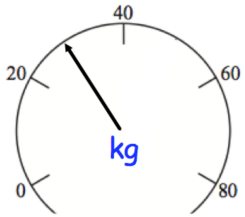

Hannah is 25kg **heavier** than Naomi.
The scales show Naomi's weight.

How heavy is Hannah?

Louisa is reading a book.

She has reached **chapter** XXIII

Write XXIII in **figures**

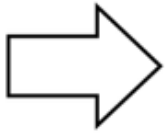

Draw all the lines of symmetry onto the arrow

Name: _____ Primary 5-a-day Silver

23rd July

$1{,}670 - 901$

$96 \div 12$

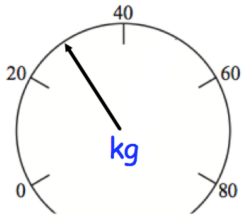

Hannah is 25kg **heavier** than Naomi.
The scales show Naomi's weight.

How heavy is Hannah?

Louisa is reading a book.

She has reached **chapter** XXIII

Write XXIII in **figures**

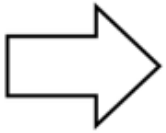

Draw all the lines of symmetry onto the arrow