Name: _____ Primary 5-a-day Silver

26th July

$4 - 9$	$0.7 + 0.8 + 0.2$
Round 829 to the nearest hundred	Round 1,708 to the nearest thousand
A tin has 150 cookies inside. 8 children each take 9 cookies. How many cookies are left in the tin?	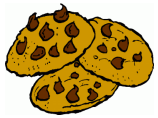
What is 210 minutes in hours and minutes?	hours minutes

Name: _____ Primary 5-a-day Silver

26th July

$4 - 9$	$0.7 + 0.8 + 0.2$
Round 829 to the nearest hundred	Round 1,708 to the nearest thousand
A tin has 150 cookies inside. 8 children each take 9 cookies. How many cookies are left in the tin?	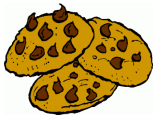
What is 210 minutes in hours and minutes?	hours minutes

© Corbettmaths 2017 www.corbettmaths.com