Name: _____ Primary 5-a-day Silver

3rd July

16×100	$5.6 - 2.9$
At 9am, there were 812 cars in a car park. By 10am, 95 cars had left the car park 239 cars had entered the car park	How many cars are there in the car park at 10am?
Draw all lines of symmetry on this triangle	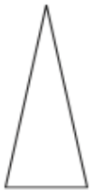
Kali is doing sit-ups She does 7 sit-ups every ten seconds. How many sit-ups does she do in three minutes?	

© Corbettmaths 2017

Name: _____ Primary 5-a-day Silver

3rd July

16×100	$5.6 - 2.9$
At 9am, there were 812 cars in a car park. By 10am, 95 cars had left the car park 239 cars had entered the car park	How many cars are there in the car park at 10am?
Draw all lines of symmetry on this triangle	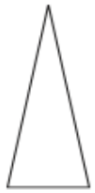
Kali is doing sit-ups She does 7 sit-ups every ten seconds. How many sit-ups does she do in three minutes?	

© Corbettmaths 2017 www.corbettmaths.com