Name: _____ Primary 5-a-day Silver

11th May

$9 \times \square = 108$

$5{,}000 \div 10$

Isla thinks of a number

She multiplies it by 3.

Her answer is 162

What was the number Isla started with?

James has 200 sweets

$\frac{3}{4}$ of the sweets are red.

How many sweets are red?

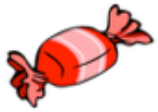

Draw a line parallel to the line CD

C _____ D

© Corbettmaths 2017

Name: _____ Primary 5-a-day Silver

11th May

$9 \times \square = 108$

$5{,}000 \div 10$

Isla thinks of a number

She multiplies it by 3.

Her answer is 162

What was the number Isla started with?

James has 200 sweets

$\frac{3}{4}$ of the sweets are red.

How many sweets are red?

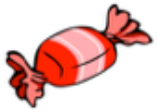

Draw a line parallel to the line CD

C _____ D

© Corbettmaths 2017

www.corbettmaths.com