Name: _____ Primary 5-a-day Silver

28th May

$\frac{5}{9} - \frac{1}{9}$

$555 + 777$

Draw a **kite**

Draw a **parallelogram**

Matthew is 1.74 metres tall

Write this height in centimetres

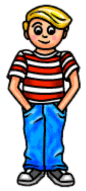

Louisa is reading a book.

She has reached **chapter** XXXIV

Write XXXIV in **figures**

© Corbettmaths 2017

Name: _____ Primary 5-a-day Silver

28th May

$\frac{5}{9} - \frac{1}{9}$

$555 + 777$

Draw a **kite**

Draw a **parallelogram**

Matthew is 1.74 metres tall

Write this height in centimetres

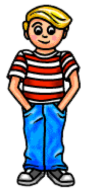

Louisa is reading a book.

She has reached **chapter** XXXIV

Write XXXIV in **figures**

© Corbettmaths 2017

www.corbettmaths.com