Name: _____ Primary 5-a-day Silver

18th October

$7 \times 4 \times 3 \times 10$	$\frac{1}{3}$ of 42
The numbers in this sequence increase by the same amount each time. Write the missing number.	114 127 140 ☐
Aiden has £195 Riley has £26 less than Aiden. Alice has £107 more than Riley. How much money do they have in total?	
What is 235 minutes in hours and minutes?	☐ hours ☐ minutes

© Corbettmaths 2017

Name: _____ Primary 5-a-day Silver

18th October

$7 \times 4 \times 3 \times 10$	$\frac{1}{3}$ of 42
The numbers in this sequence increase by the same amount each time. Write the missing number.	114 127 140 ☐
Aiden has £195 Riley has £26 less than Aiden. Alice has £107 more than Riley. How much money do they have in total?	
What is 235 minutes in hours and minutes?	☐ hours ☐ minutes

© Corbettmaths 2017 www.corbettmaths.com