Name: _____ Primary 5-a-day Bronze

14th January

$5 \times 6 \times 3$

$2000 - 30$

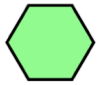

Name this shape

_____

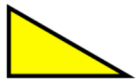

Name this shape

_____

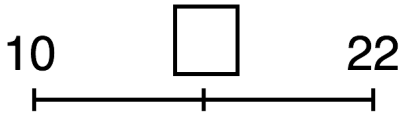

Find the number **halfway between** 10 and 22

Chair £70
Sofa £200
Table £250

Rebecca buys 2 chairs and a table

Work out the total cost

© Corbettmaths 2017

Name: _____ Primary 5-a-day Bronze

14th January

$5 \times 6 \times 3$

$2000 - 30$

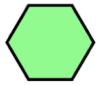

Name this shape

_____

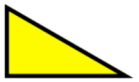

Name this shape

_____

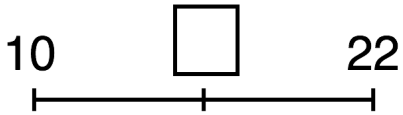

Find the number **halfway between** 10 and 22

Chair £70
Sofa £200
Table £250

Rebecca buys 2 chairs and a table

Work out the total cost

© Corbettmaths 2017

www.corbettmaths.com