Name: _____ Primary 5-a-day Gold

13th January

$50\% \; of \; 300$

38×45

Find the mean of this set of numbers

4, 9, 7, 10, 5

Olivia chooses a whole number

She divides it by 4 and then adds 8

She then divides this result by 2.

Her answer is 3.5

What was the number she started with?

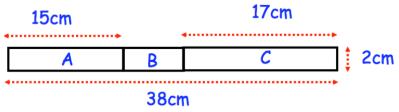

Work out the area of rectangle B

© Corbettmaths 2017

Name: _____ Primary 5-a-day Gold

13th January

$50\% \; of \; 300$

38×45

Find the mean of this set of numbers

4, 9, 7, 10, 5

Olivia chooses a whole number

She divides it by 4 and then adds 8

She then divides this result by 2.

Her answer is 3.5

What was the number she started with?

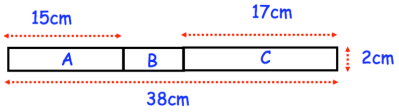

Work out the area of rectangle B

© Corbettmaths 2017