Name: _____ Primary 5-a-day Platinum

18th May

40% of $2{,}500$

150^2

h = 13 **m** = 7

Work out the value of **7m** – **h**

Lucy bought a motorbike.

She paid a deposit of £1,499 and 48 payments of £275.

How much did Lucy pay in total?

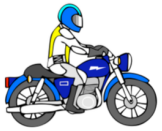

The size of a diameter is 14.75cm

What size is the radius of the circle?

© Corbettmaths 2017

Name: _____ Primary 5-a-day Platinum

18th May

40% of $2{,}500$

150^2

h = 13 **m** = 7

Work out the value of **7m** – **h**

Lucy bought a motorbike.

She paid a deposit of £1,499 and 48 payments of £275.

How much did Lucy pay in total?

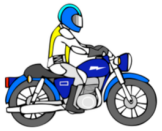

The size of a diameter is 14.75cm

What size is the radius of the circle?

© Corbettmaths 2017

www.corbettmaths.com